How many apples?

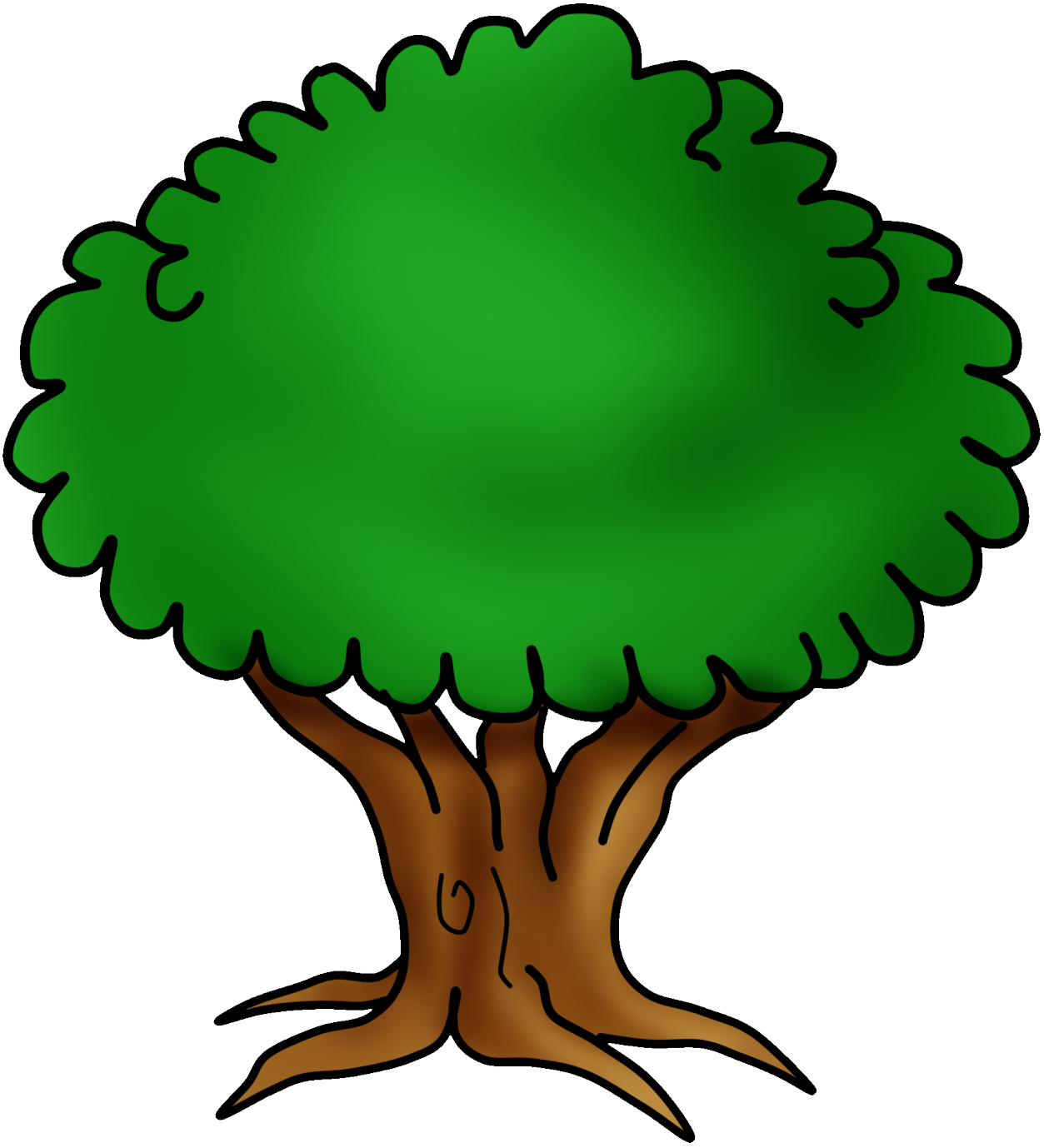

0

© www.ActivityVillage.co.uk

Activity Village

How many apples?

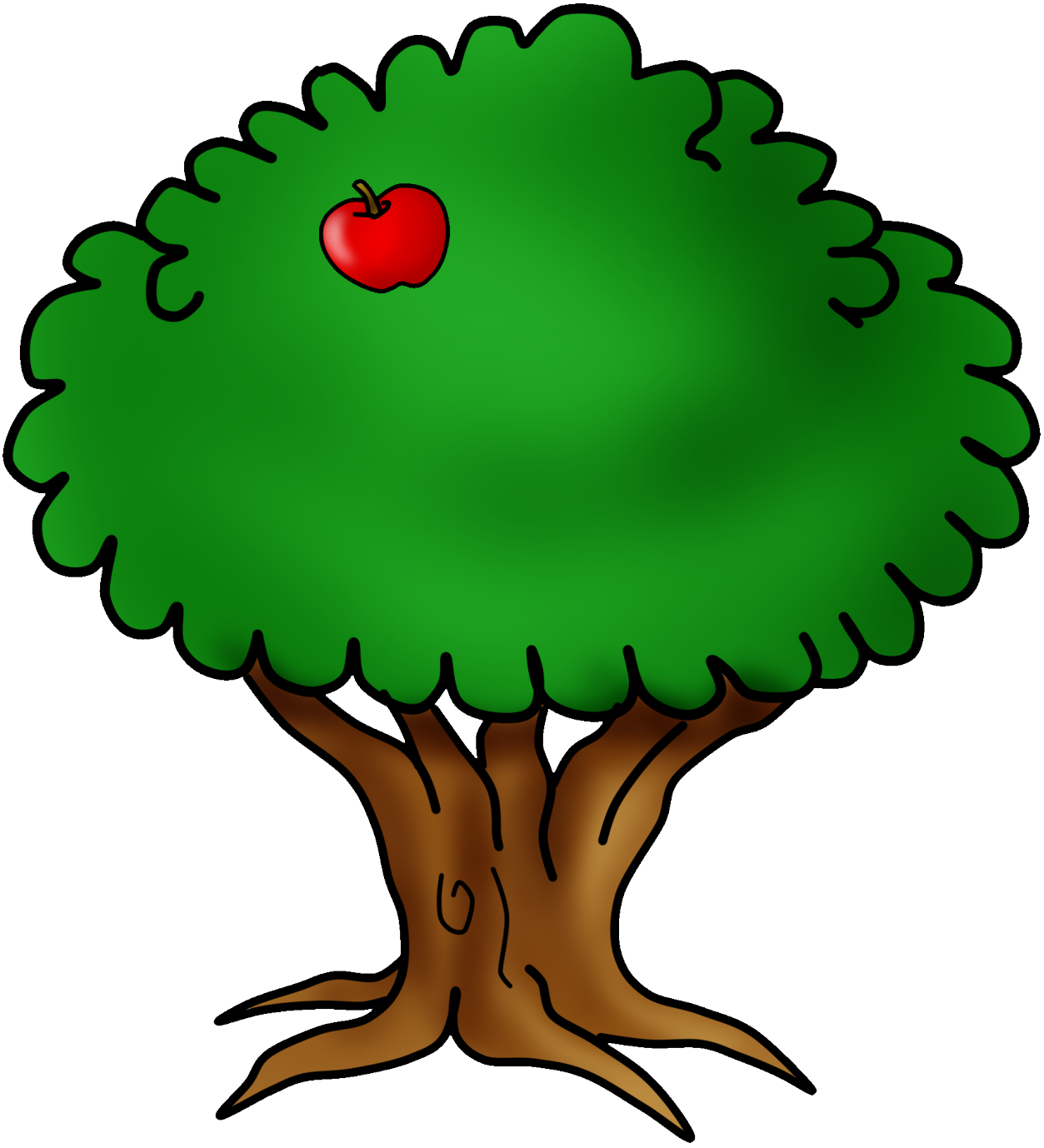

1

© www.ActivityVillage.co.uk

Activity Village

How many apples?

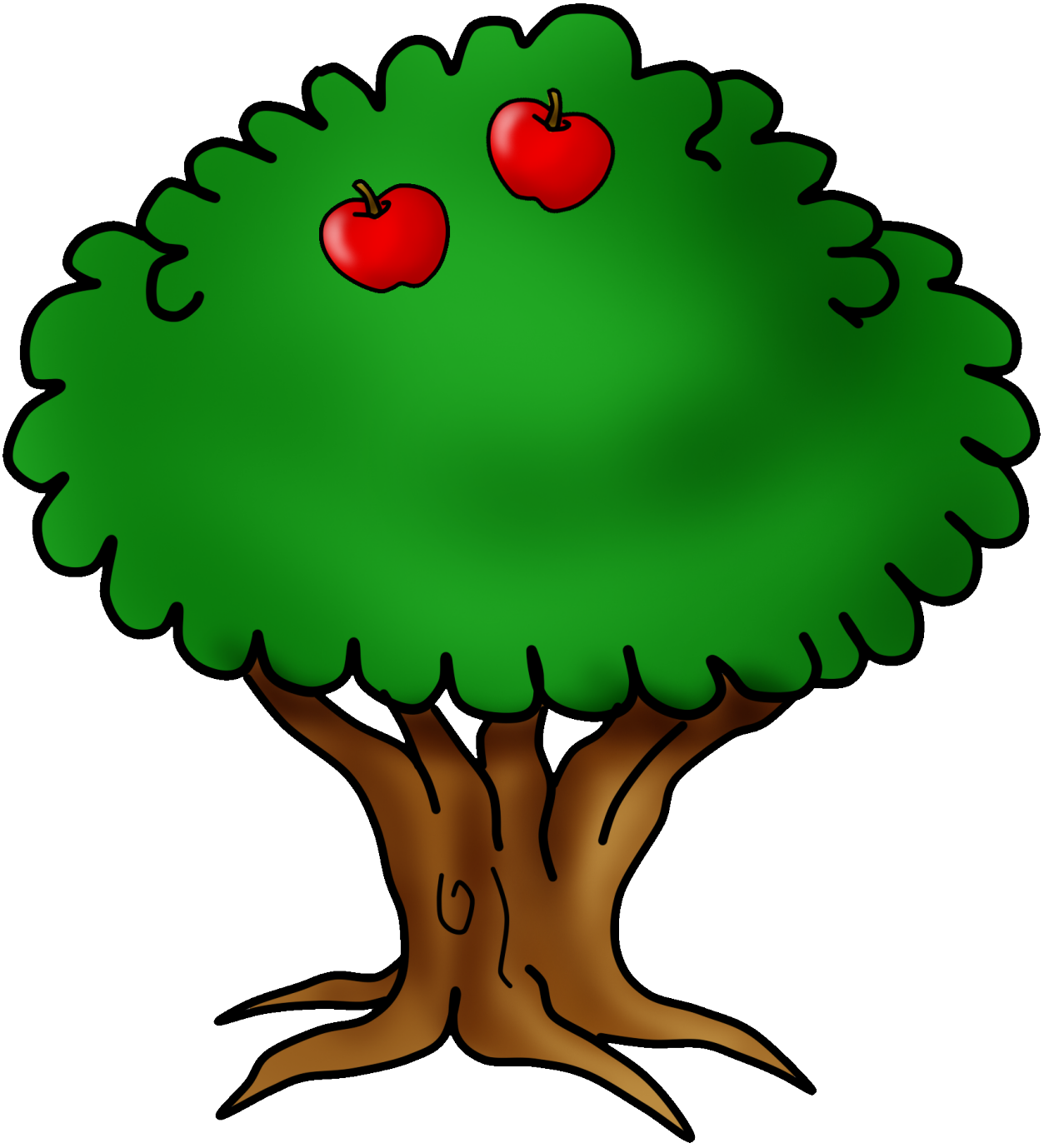

2

© www.ActivityVillage.co.uk

How many apples?

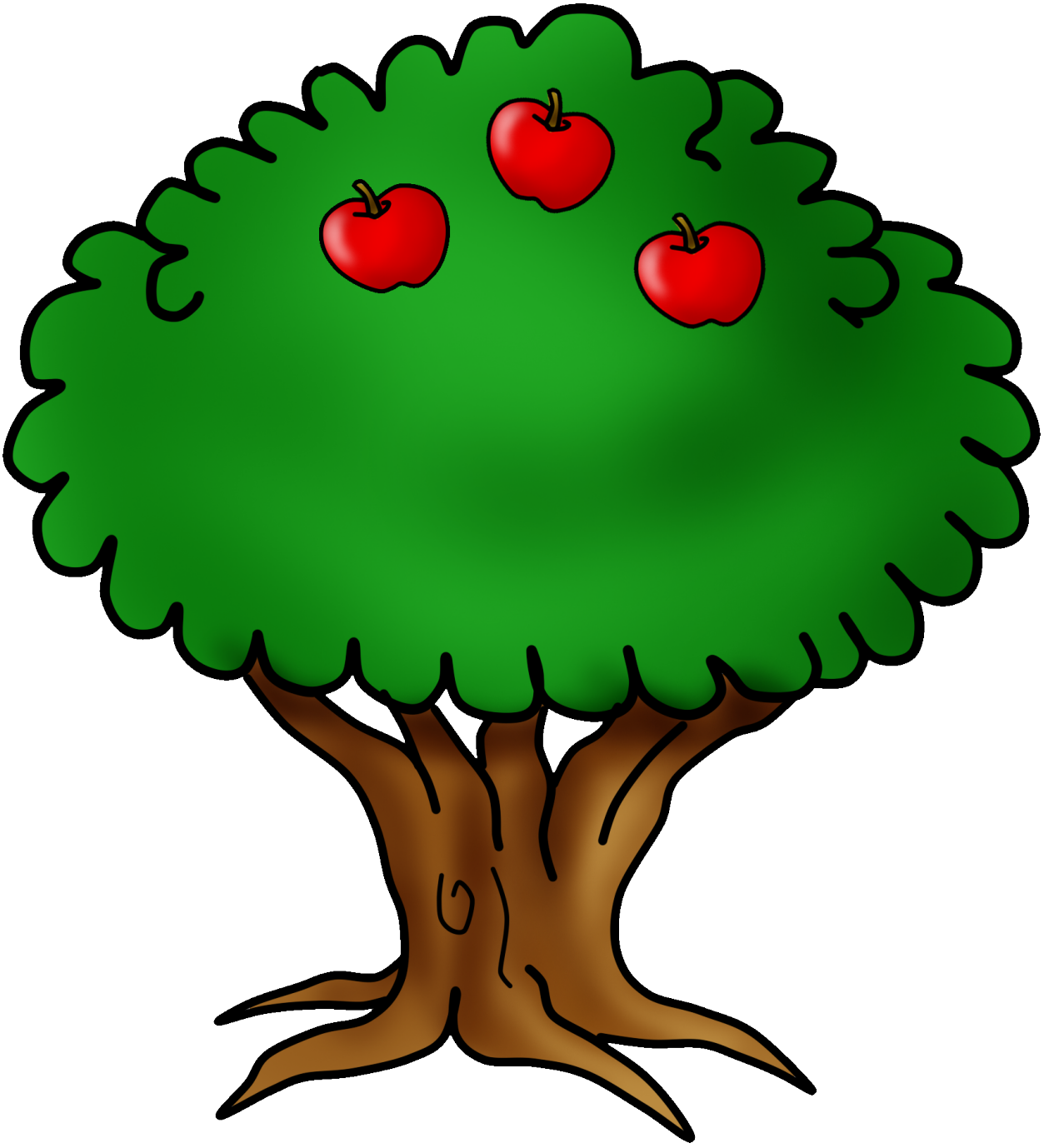

3

© www.ActivityVillage.co.uk

How many apples?

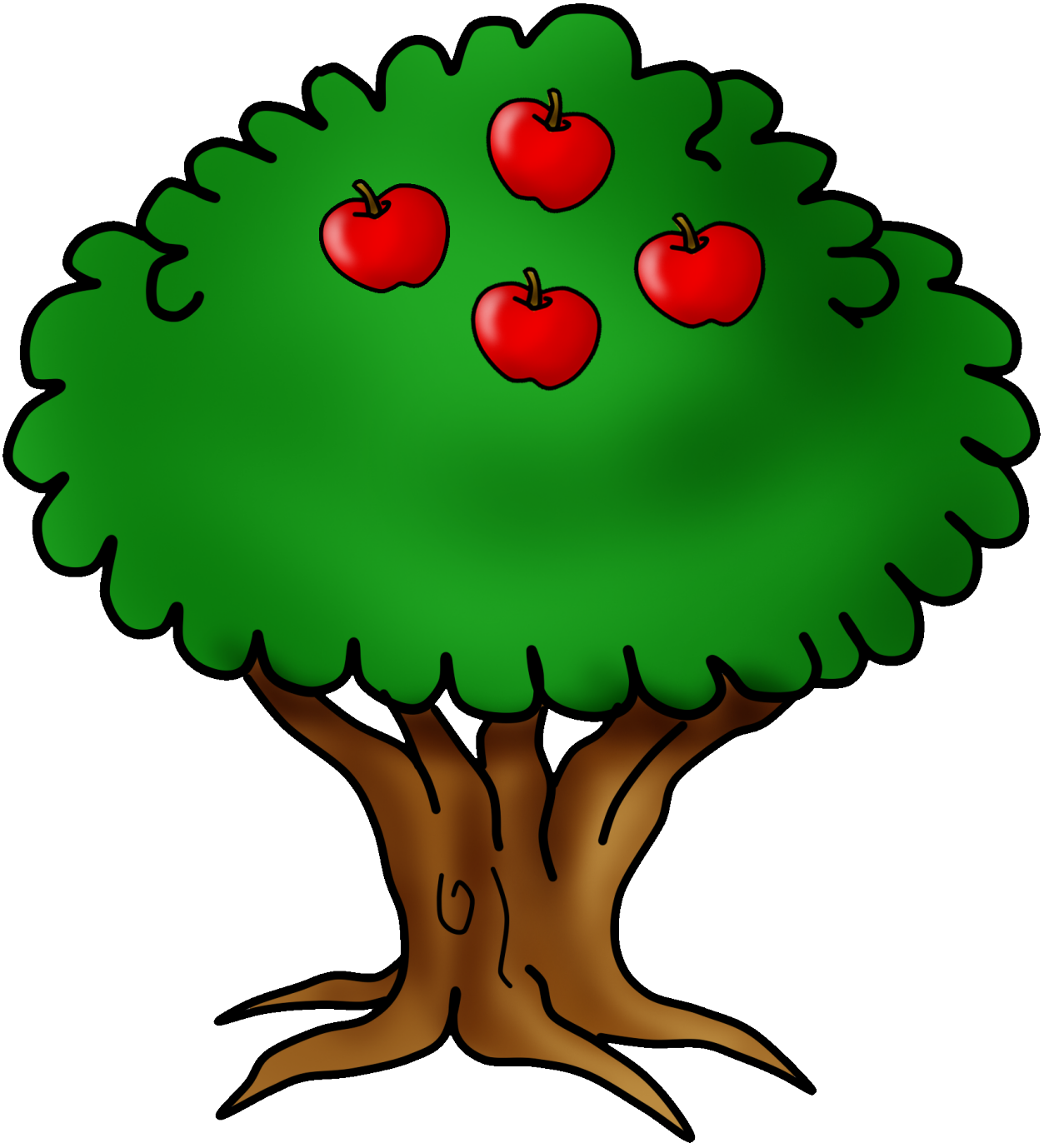

4

© www.ActivityVillage.co.uk

How many apples?

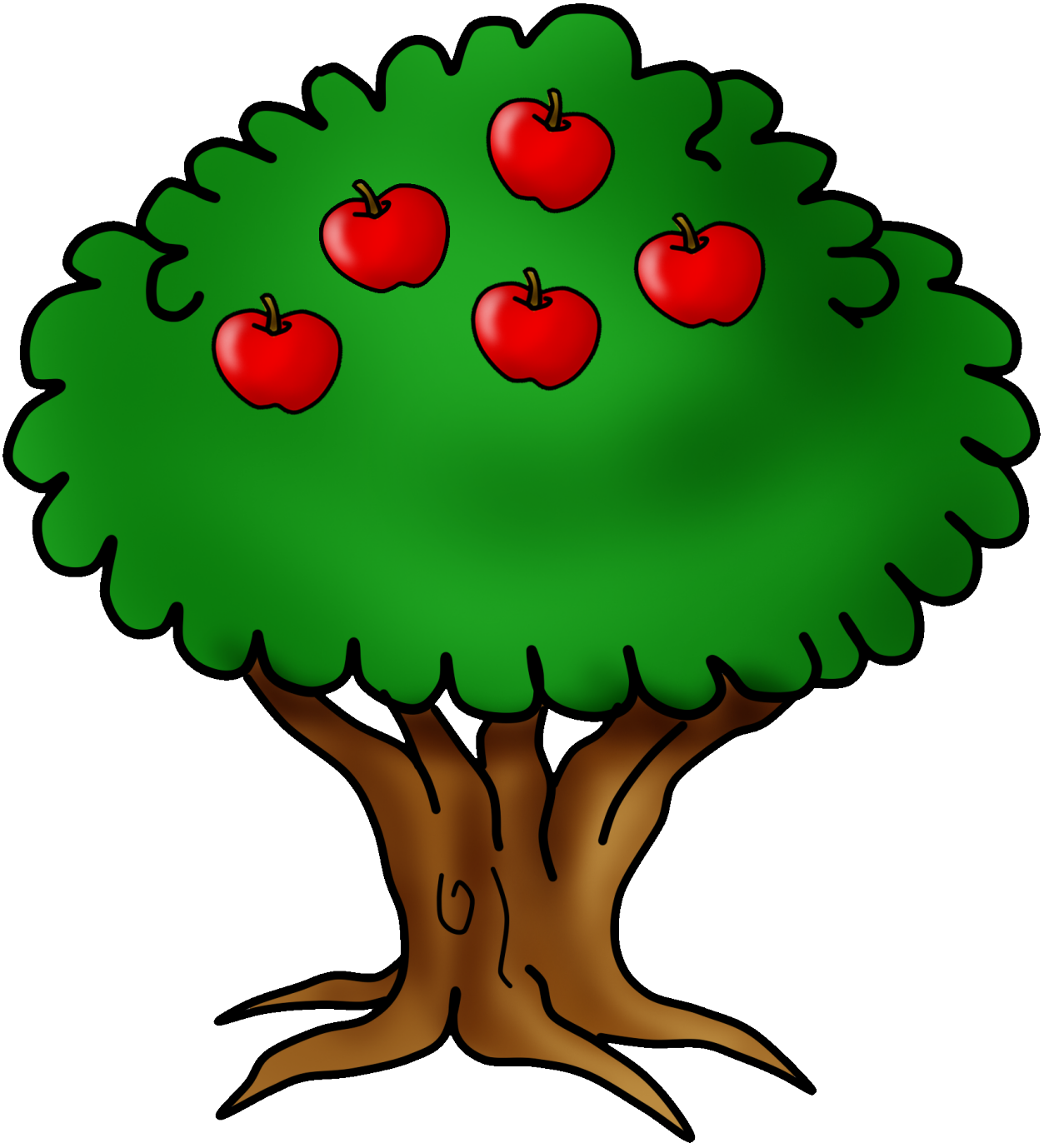

5

© www.ActivityVillage.co.uk

Activity Village

How many apples?

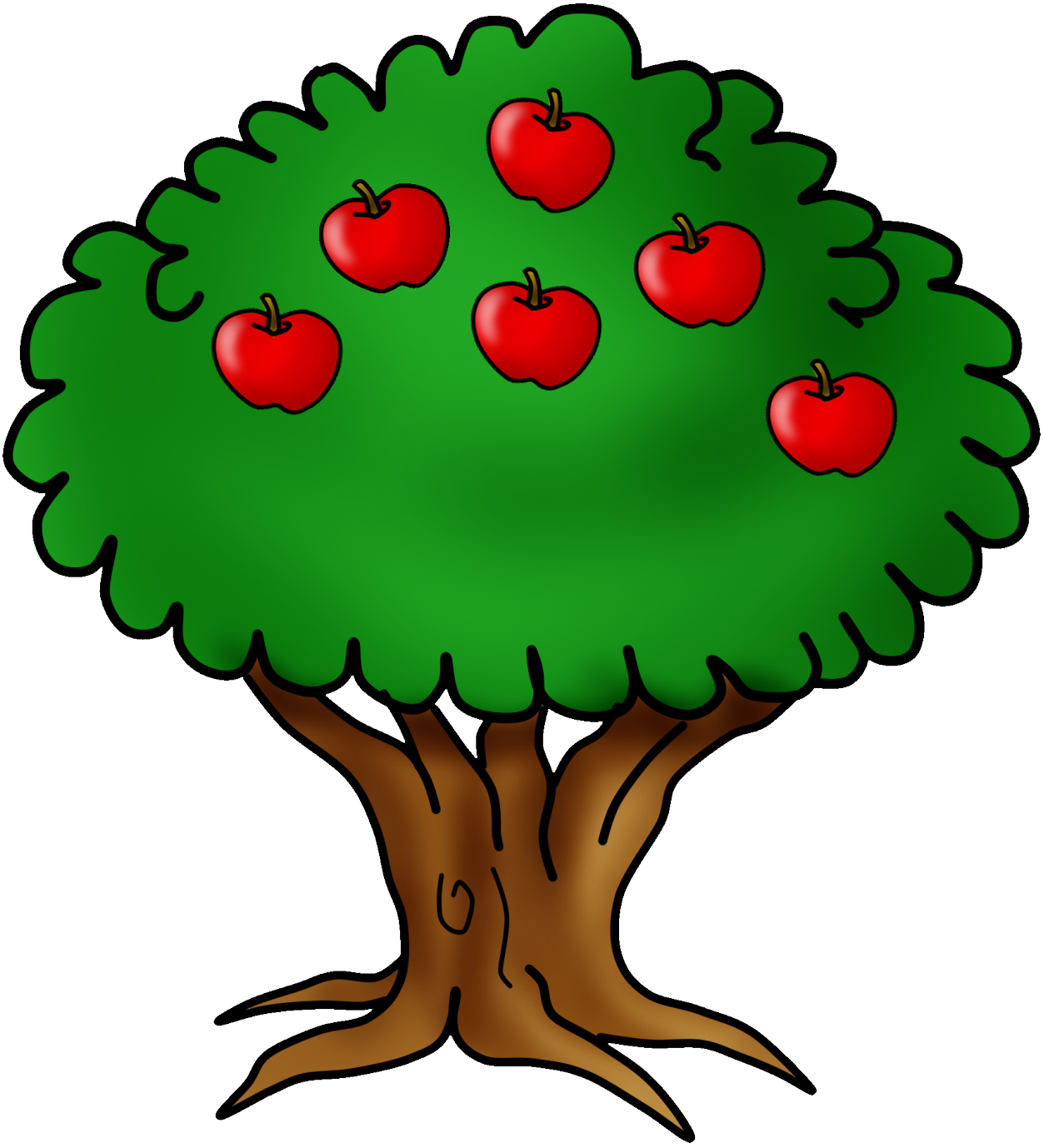

6

© www.ActivityVillage.co.uk

Activity Village

How many apples?

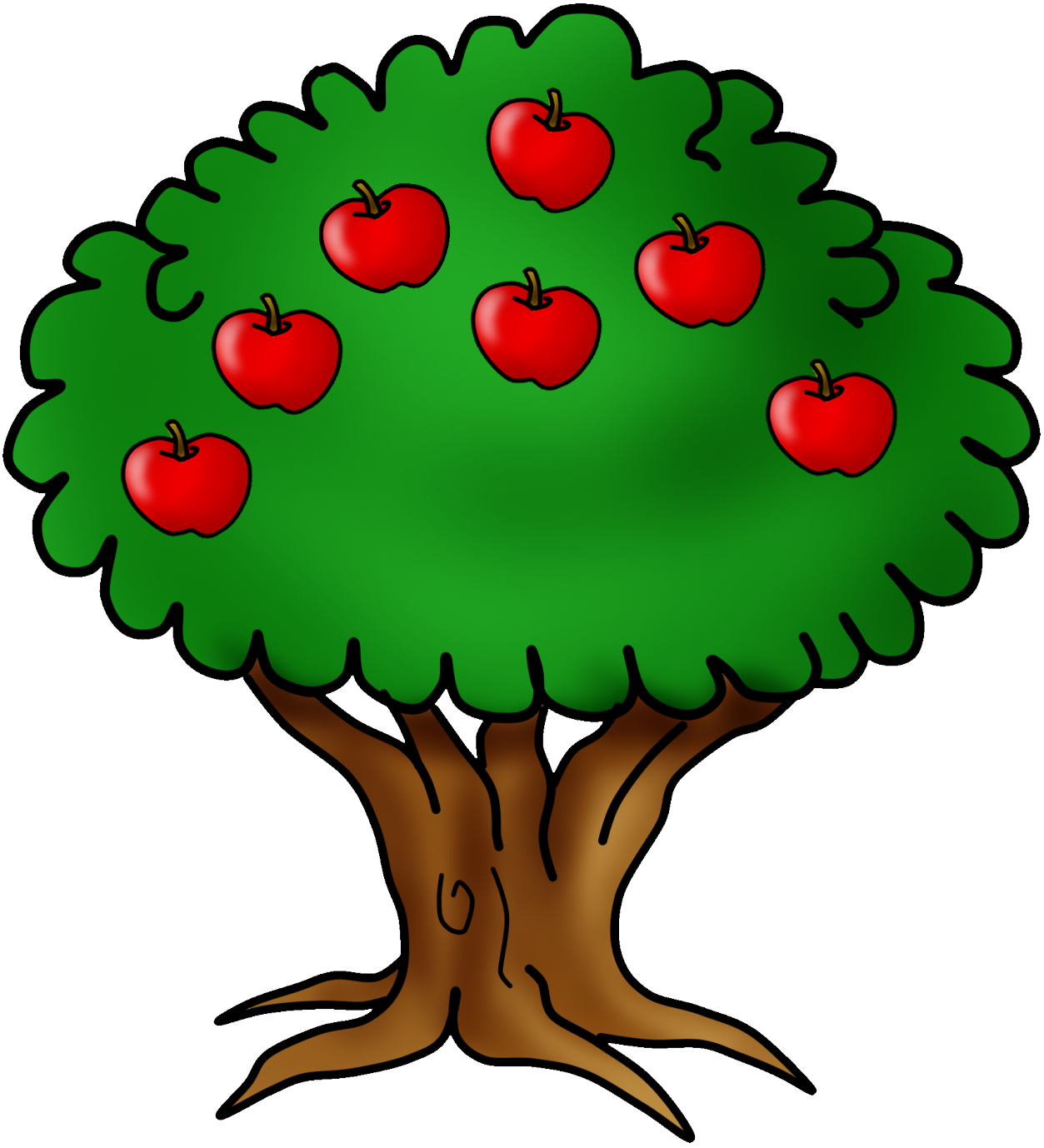

7

© www.ActivityVillage.co.uk

How many apples?

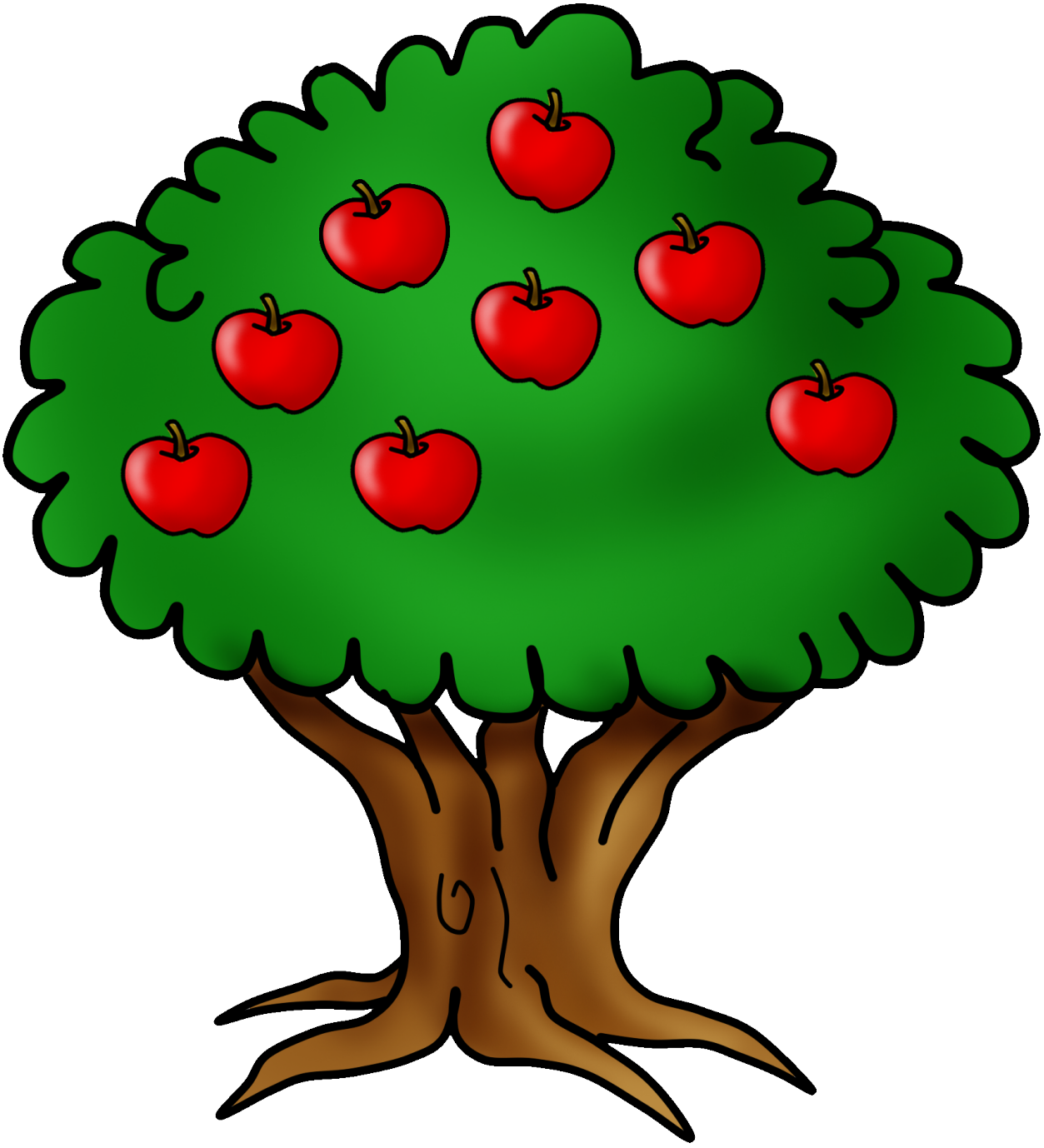

8

© www.ActivityVillage.co.uk

Activity Village

How many apples?

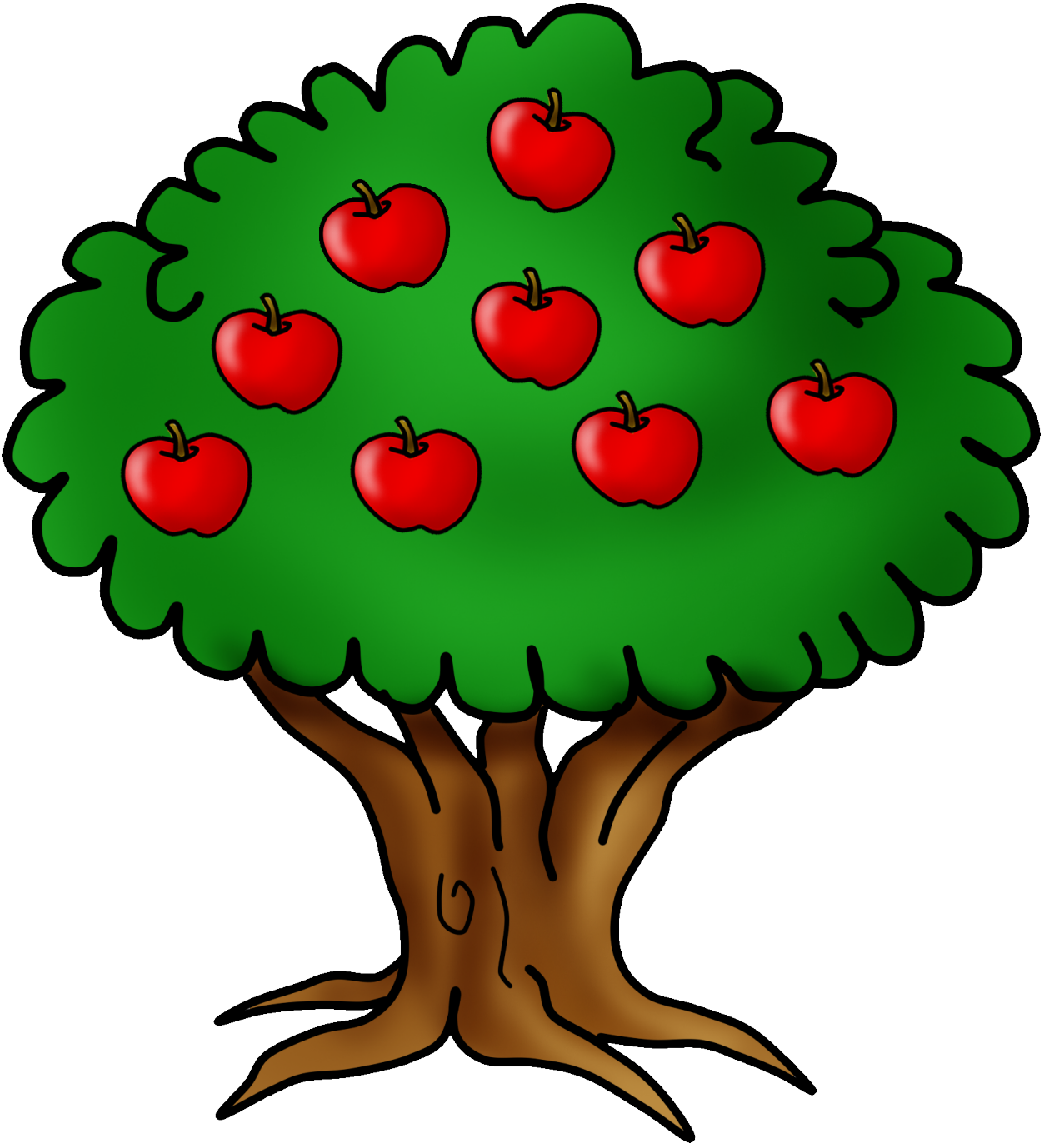

9

© www.ActivityVillage.co.uk

Activity Village

How many apples?

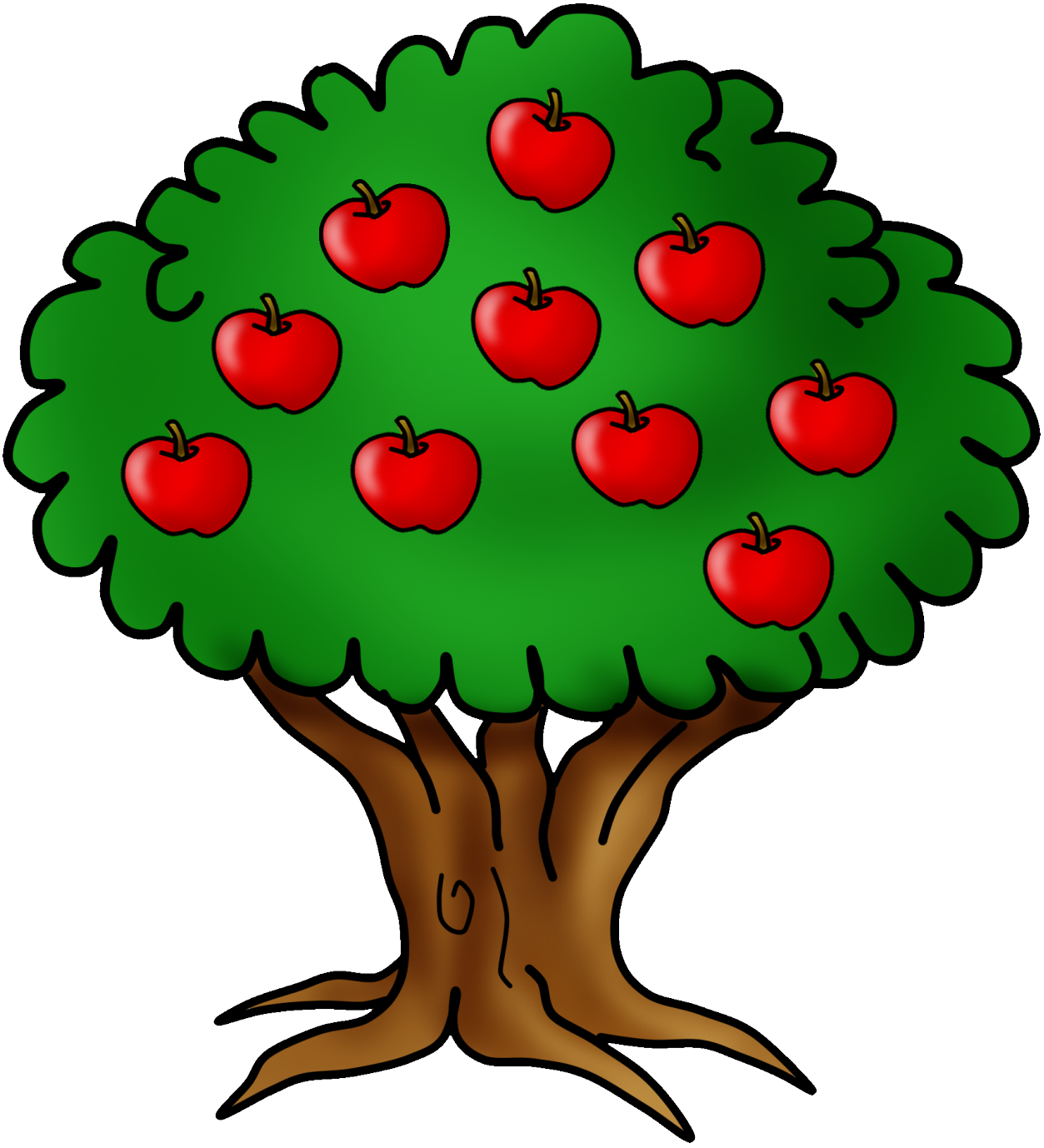

10

© www.ActivityVillage.co.uk

Activity Village